Similar Triangles

1. If two triangles are congruent, what does that mean?

_____

_____

_____

2. If two triangles are similar, what does that mean?

_____

_____

_____

3.

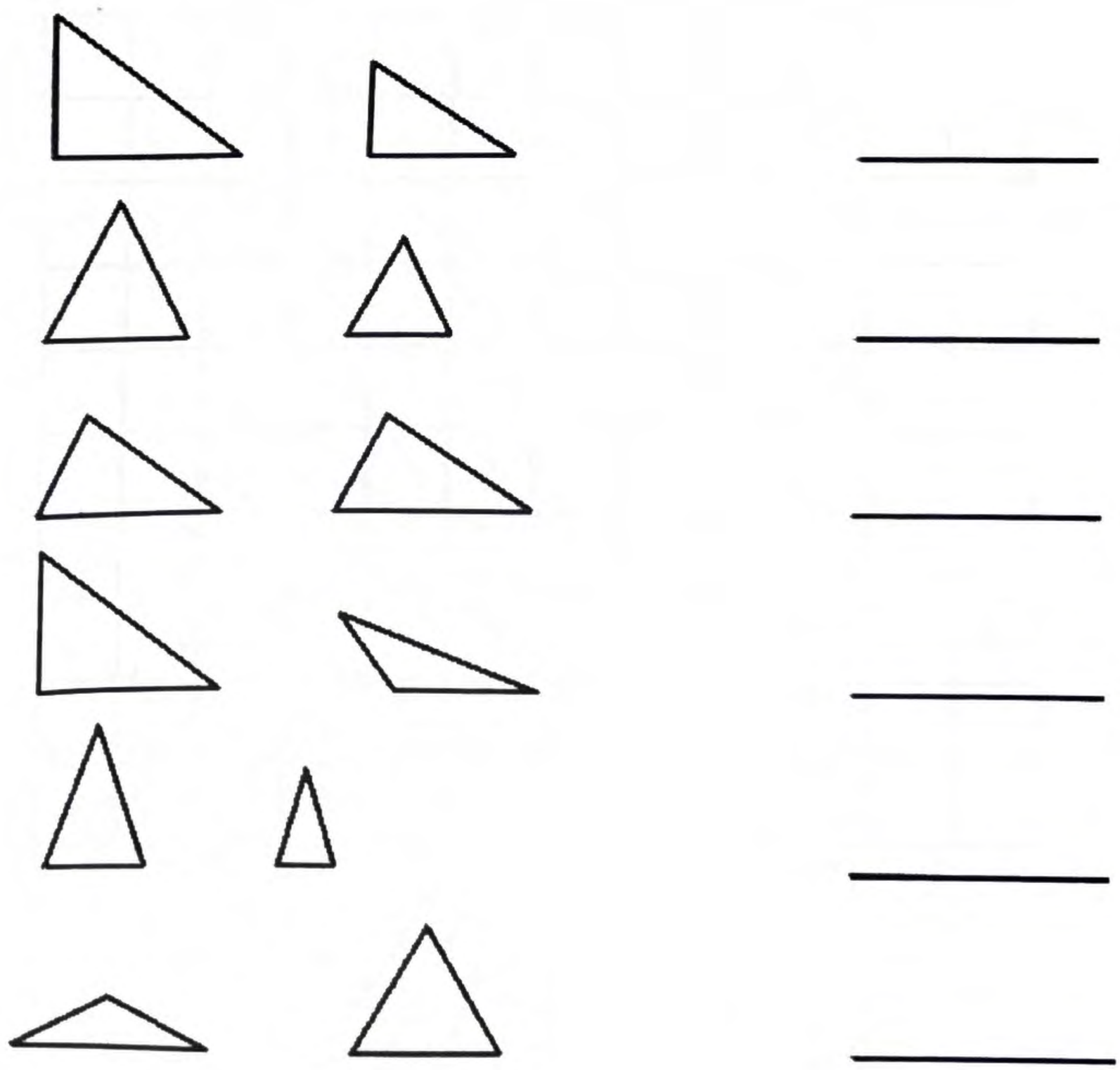

Write if the triangles are similar, congruent, or neither.